Drawing the Times: Quarter To

Draw the time on each clock.

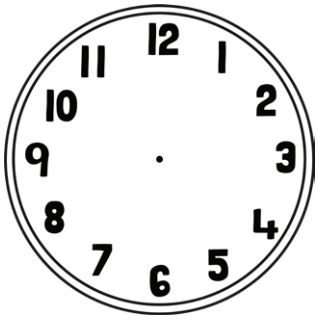

quarter to 9

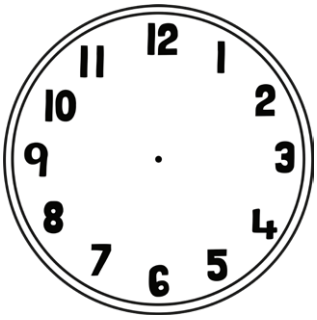

quarter to 3

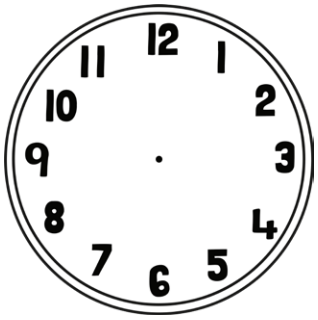

quarter to 5

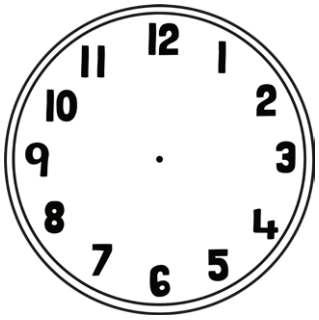

quarter to 1

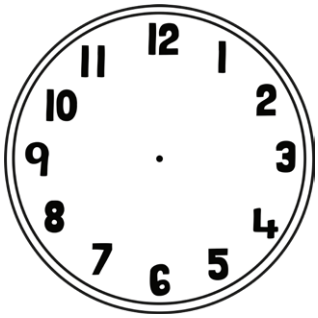

quarter to 7

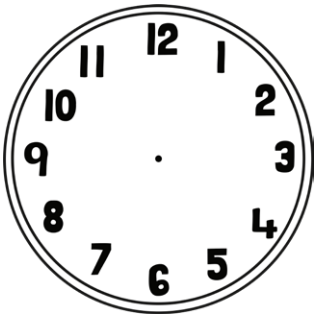

quarter to 8

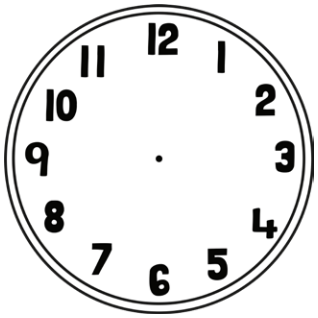

quarter to 10

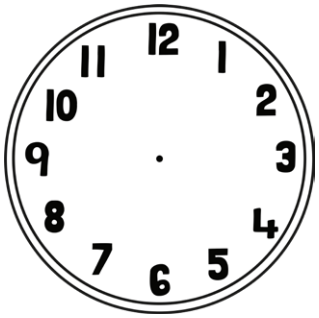

quarter to 12

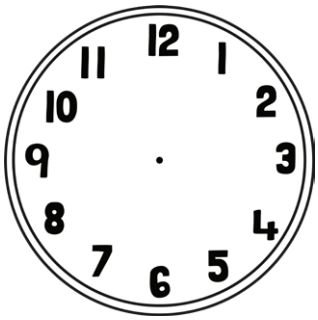

quarter to 11

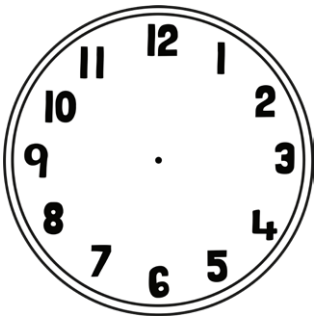

quarter to 4

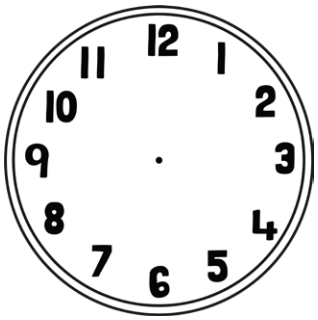

quarter to 6

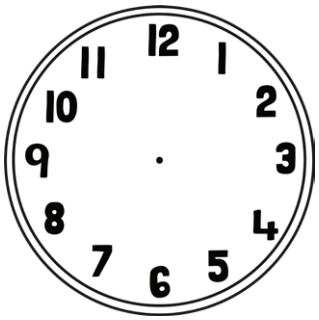

quarter to 2

Drawing the Times: Quarter To

Answers

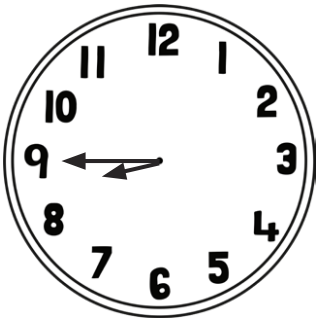

quarter to 9

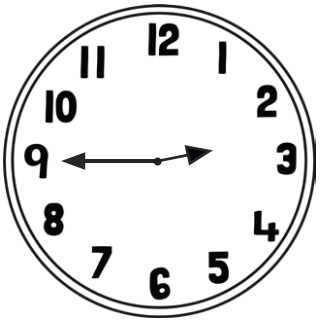

quarter to 3

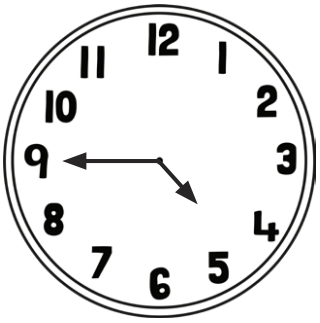

quarter to 5

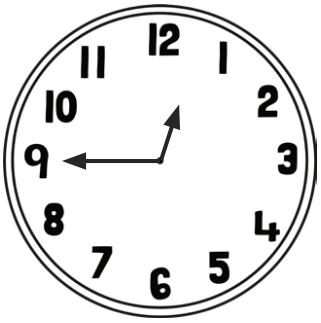

quarter to 1

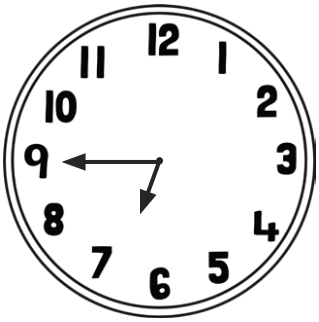

quarter to 7

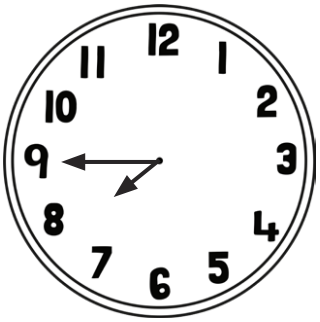

quarter to 8

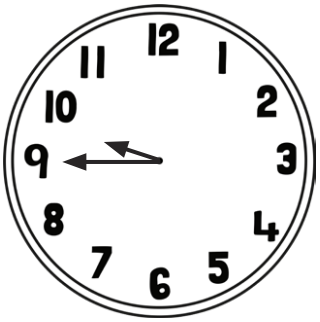

quarter to 10

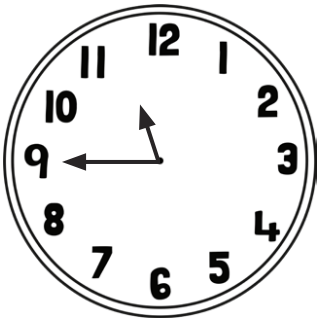

quarter to 12

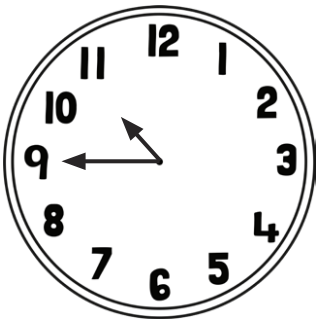

quarter to 11

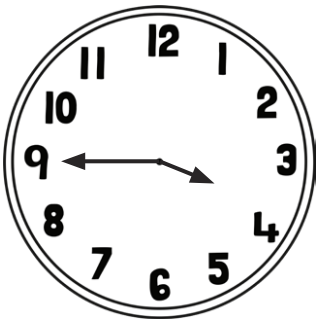

quarter to 4

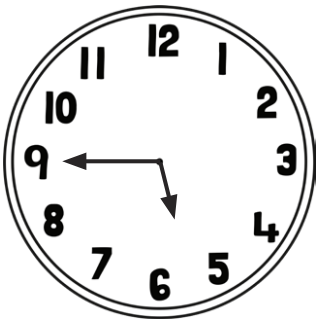

quarter to 6

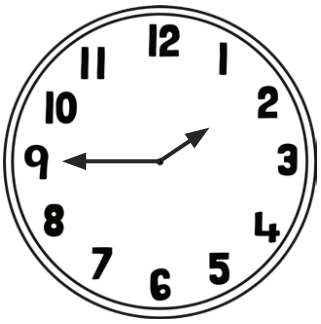

quarter to 2

Drawing the Times: Quarter Past

Draw the time on each clock.

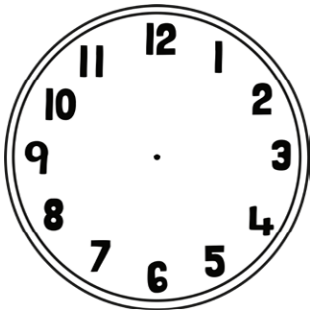

quarter past 9

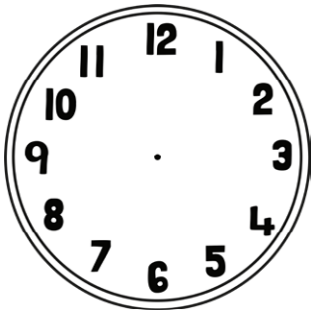

quarter past 3

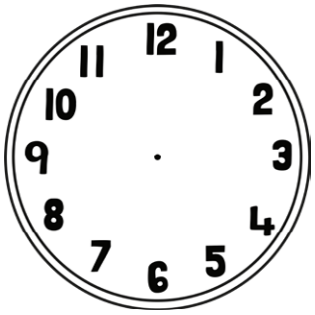

quarter past 5

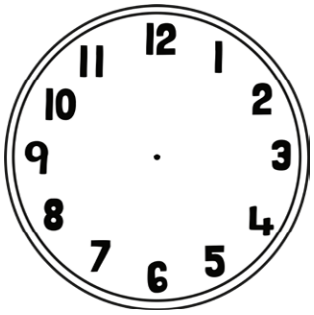

quarter past 1

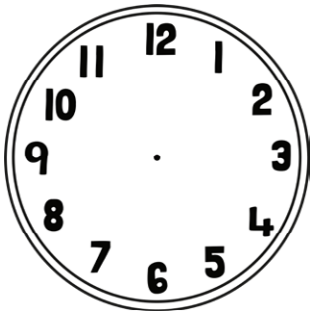

quarter past 7

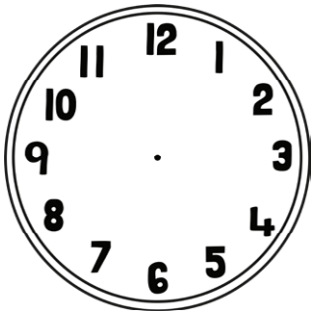

quarter past 8

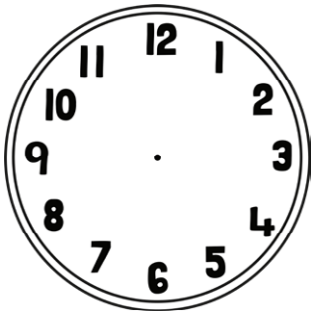

quarter past 10

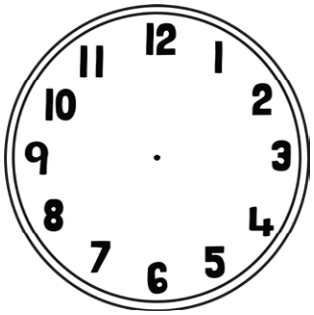

quarter past 12

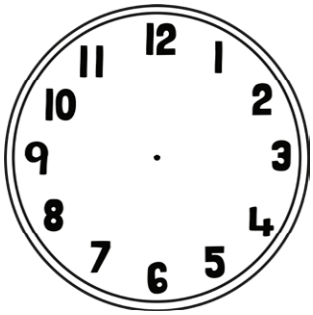

quarter past 11

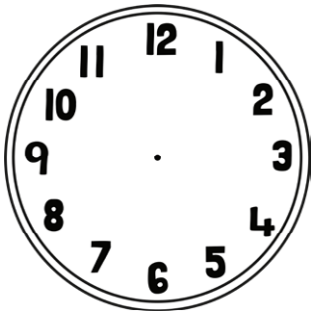

quarter past 4

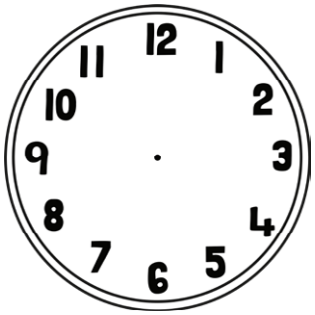

quarter past 6

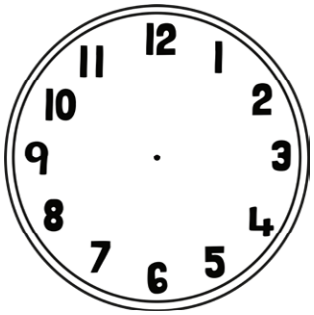

quarter past 2

Drawing the Times: Quarter Past

Answers

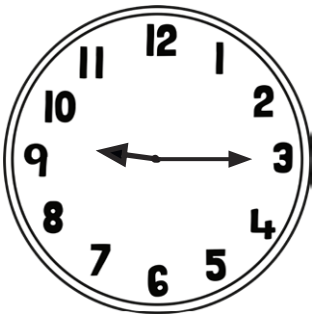

quarter past 9

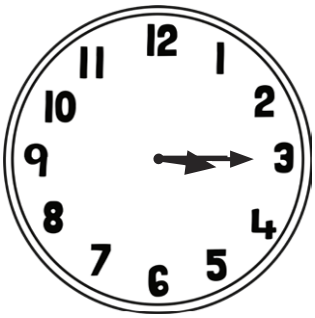

quarter past 3

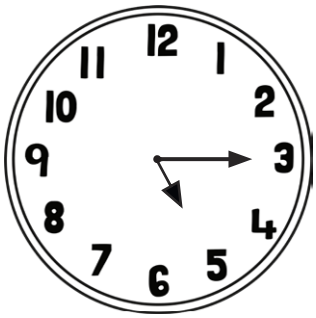

quarter past 5

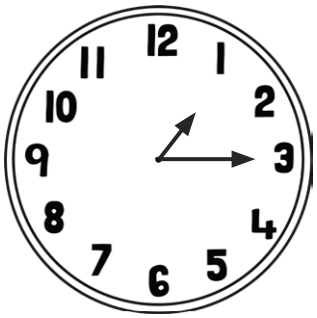

quarter past 1

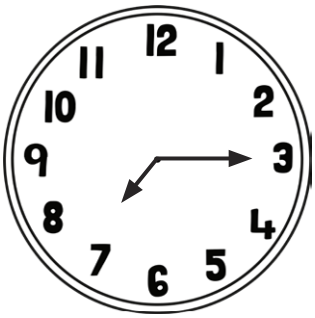

quarter past 7

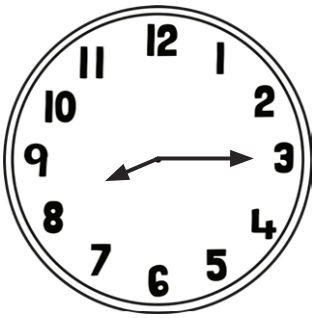

quarter past 8

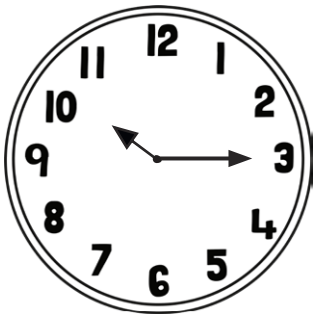

quarter past 10

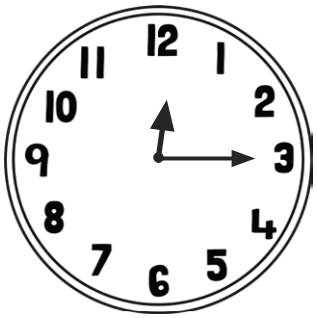

quarter past 12

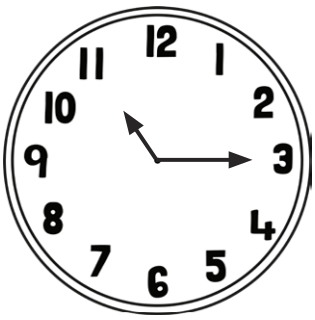

quarter past 11

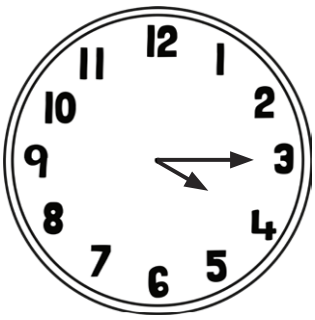

quarter past 4

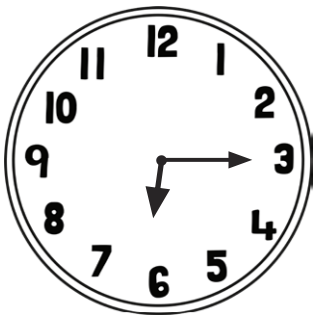

quarter past 6

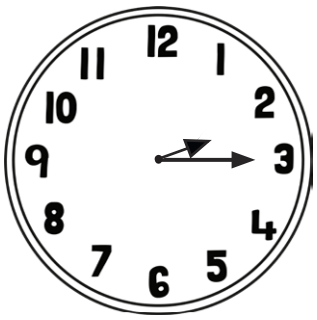

quarter past 2

Drawing the Times: Quarter Past and Quarter To

Draw the time on each clock.

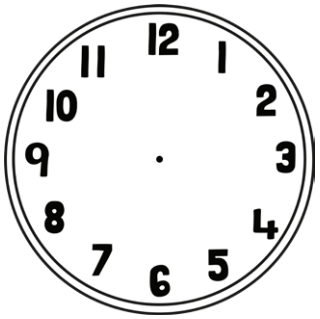

quarter past 9

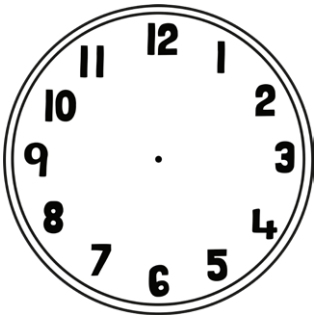

quarter past 3

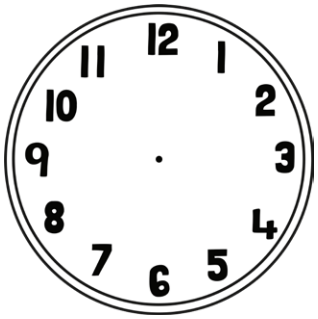

quarter to 5

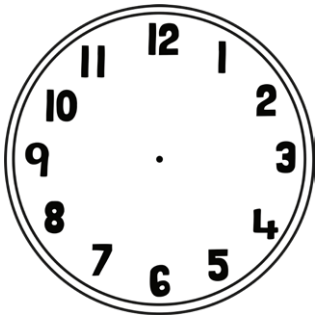

quarter past 2

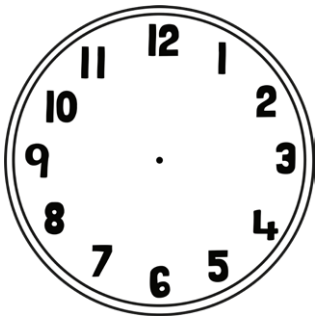

quarter past 7

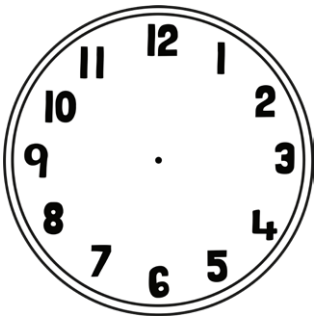

quarter to 8

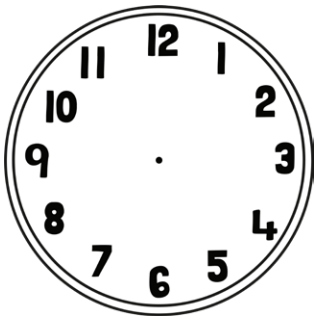

quarter past 10

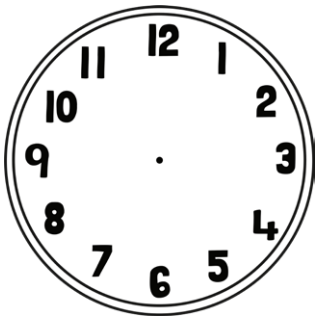

quarter to 12

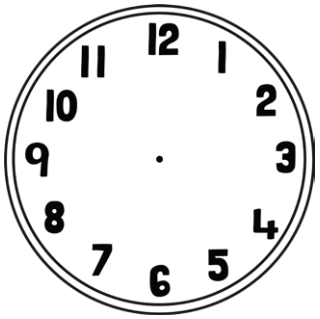

quarter past 4

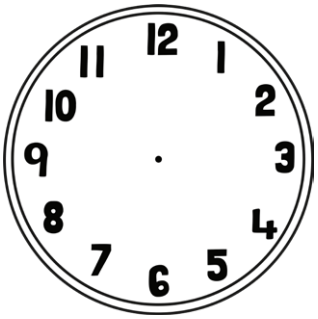

quarter past 11

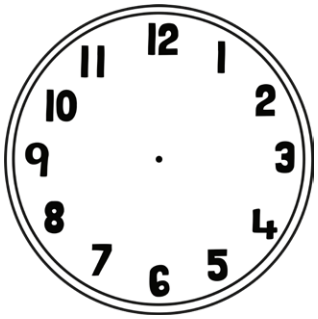

quarter to 6

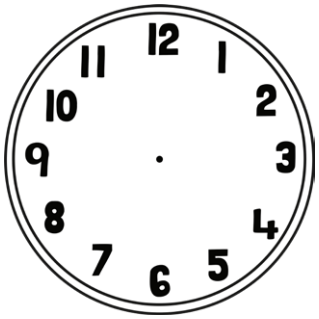

quarter to 1

Drawing the Times: Quarter Past and Quarter To Answers

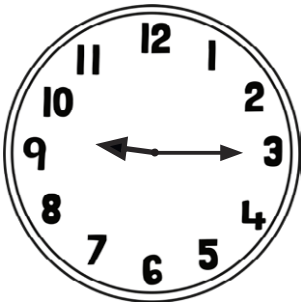

quarter past 9

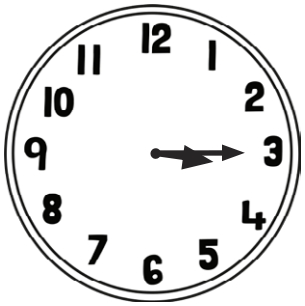

quarter past 3

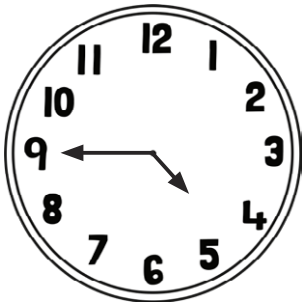

quarter to 5

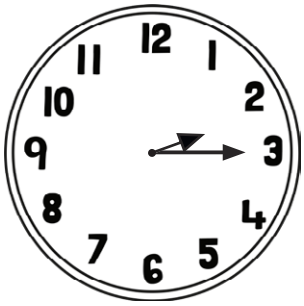

quarter past 2

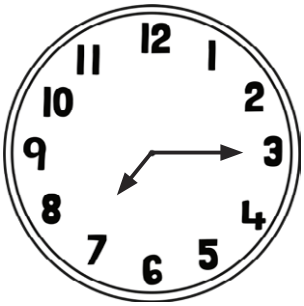

quarter past 7

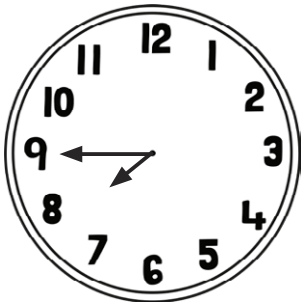

quarter to 8

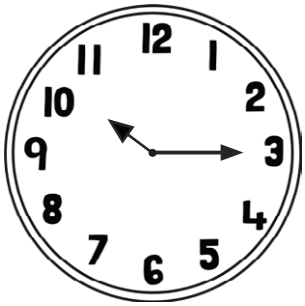

quarter past 10

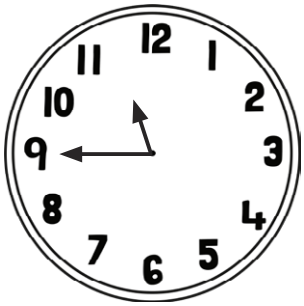

quarter to 12

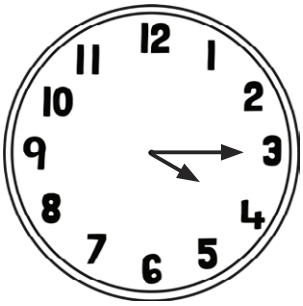

quarter past 4

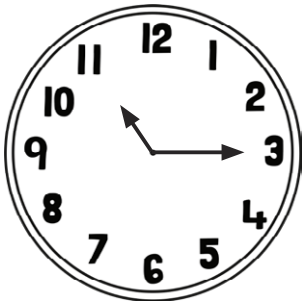

quarter past 11

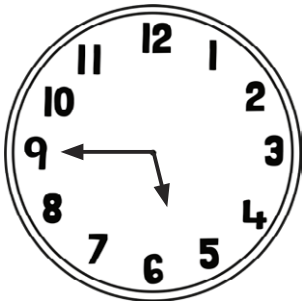

quarter to 6

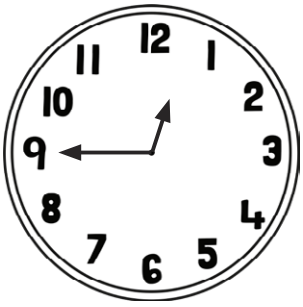

quarter to 1